Name _____

**Topic A: Compositions and Decompositions of 2, 3, 4, and 5**

1.

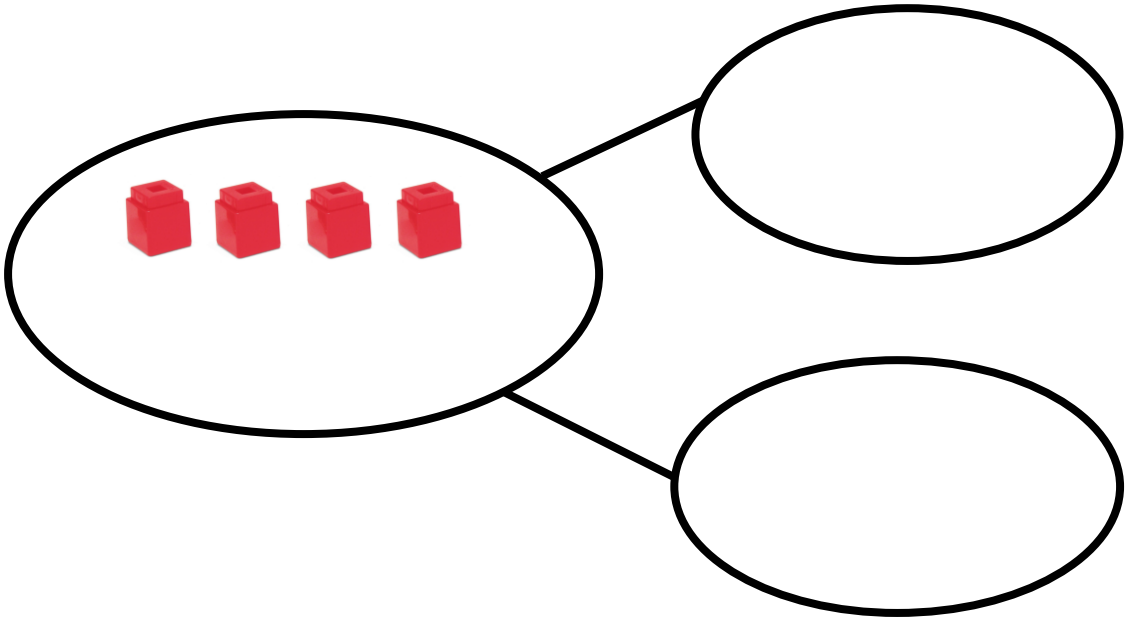

Complete the number bond.

2.

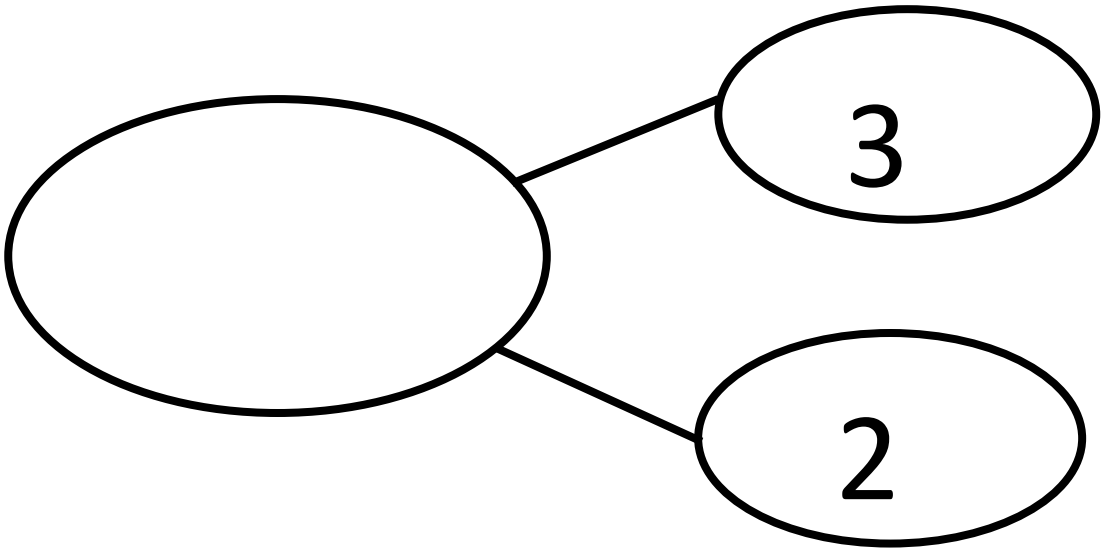

Complete the number bond.

3. Circle two numbers that make 5.

**1** **3** **4** **7**

**Topic B: Decompositions and Compositions of 6, 7, and 8 into Number Pairs**

4.

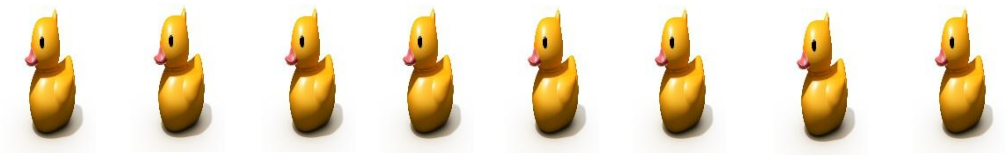

Circle 6 ducks.

5.

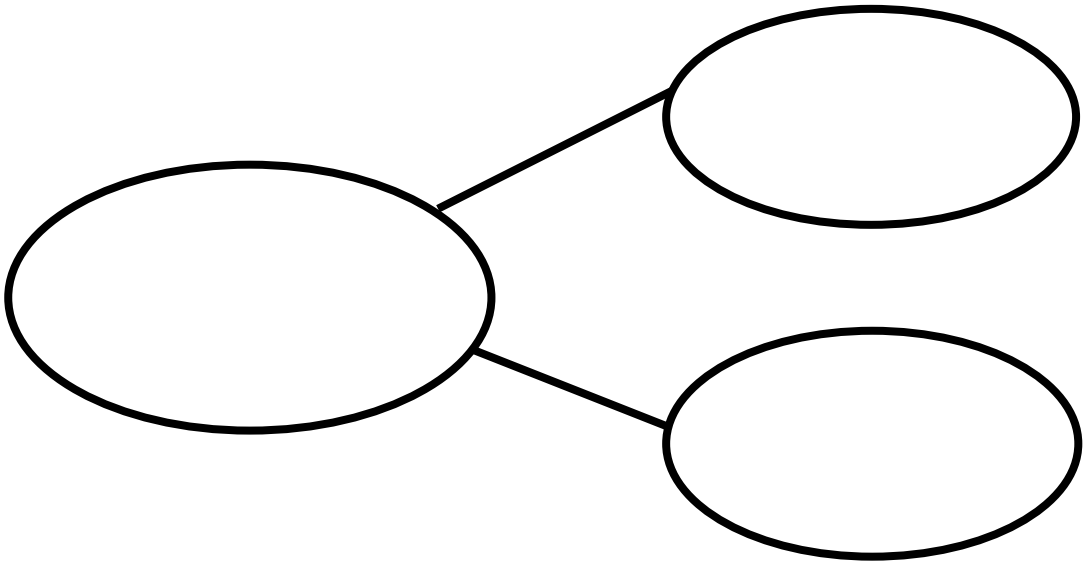

Complete the number bond for 7.

**Topic C: Addition with Totals of 6, 7, and 8**

6a.

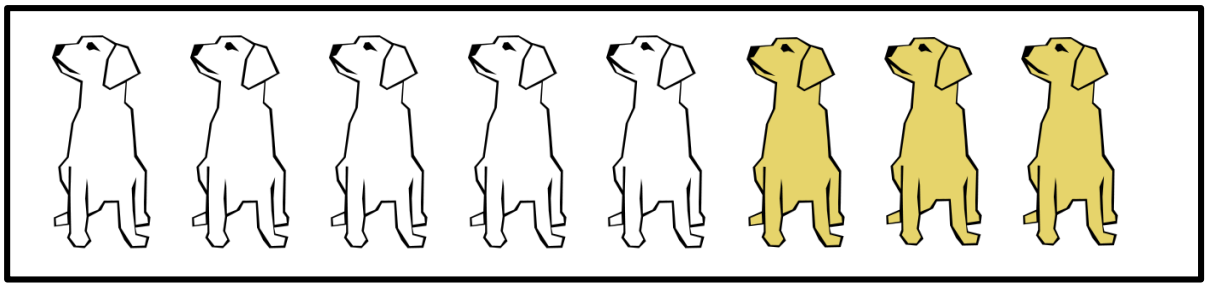

There are 5 white puppies and 3 brown puppies in the yard. Use the picture to help you. How many puppies are in the yard? _____

6b. Write addition sentences to match this story.

☐ + ☐ = ☐

☐ = ☐ + ☐

**Topic D: Subtraction from Numbers to 8**

7a.

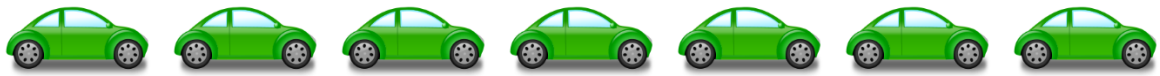

Use the picture to help you. Jacob was playing with 7 toy cars. He put 4 cars away. How many cars was Jacob still playing with? _____

7b. Write a subtraction sentence that matches the story.

☐ - ☐ = ☐